3

Why do you think Kiran represented 391 as 300 + 90 + 1?

3

If you had to explain Kiran's steps to a friend, how would you do it?

3

You subtracted the hundreds first, right?

3

You wrote 'cross out' here. Can you explain what that means?

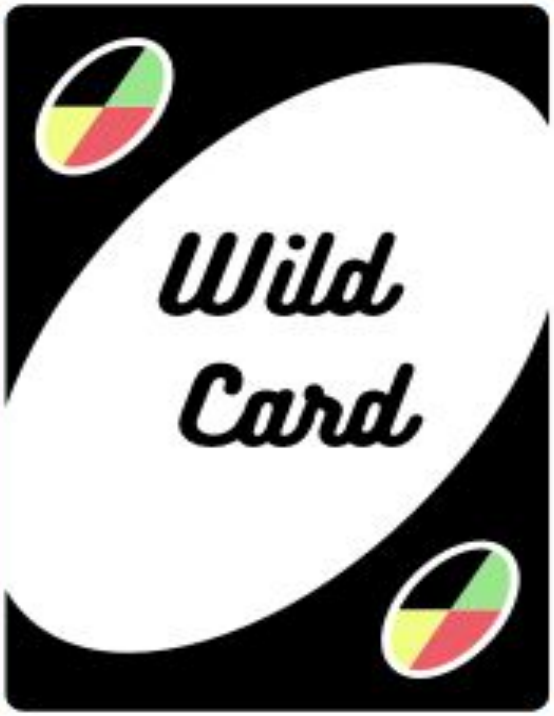

3

How does Jada's drawing represent the subtraction problem?

Grade 3

imagine learning

Grade 3

imagine learning

Grade 3

imagine learning

Grade 3

imagine learning

Grade 3

imagine learning

Grade 3

imagine learning

4

How many zeros are in 80,003?

4

Explain how you checked your answer with addition in example *a* ?

4

How can you use your strategy for *c* to help you solve *d?*

4

What do you do when a subtraction problem has zeros, like 8003 – 2615?

How can you tell when you need to regroup?

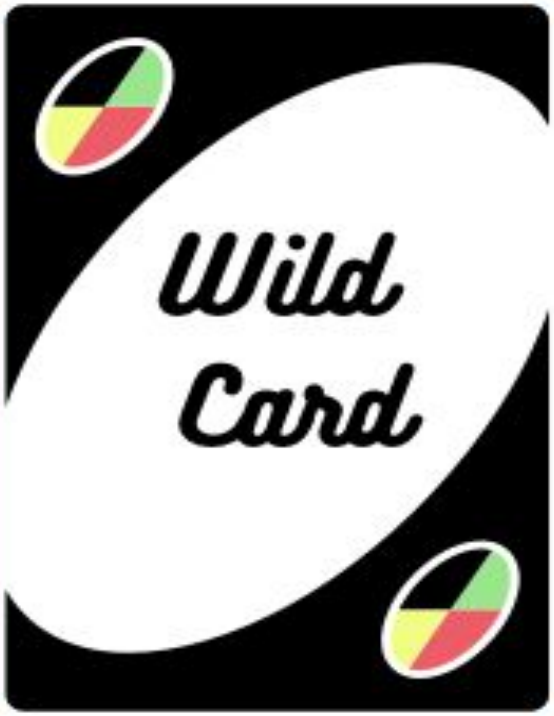

4

What is 80,003 – 2,615?

Grade 4

imagine learning

Grade 4

imagine learning

Grade 4

imagine learning

Grade 4

imagine learning

Grade 4

imagine learning

Grade 4

imagine learning

5

What's the place value of the 5 in the number 7.35?

5

What is 100.8 – 6.03?

5

Can you describe a different strategy that you could use to subtract 7.35 – 2.6? How might that strategy be more or less efficient than what you did?

5

Did you get the correct answer for 100.8 – 6.03 ?

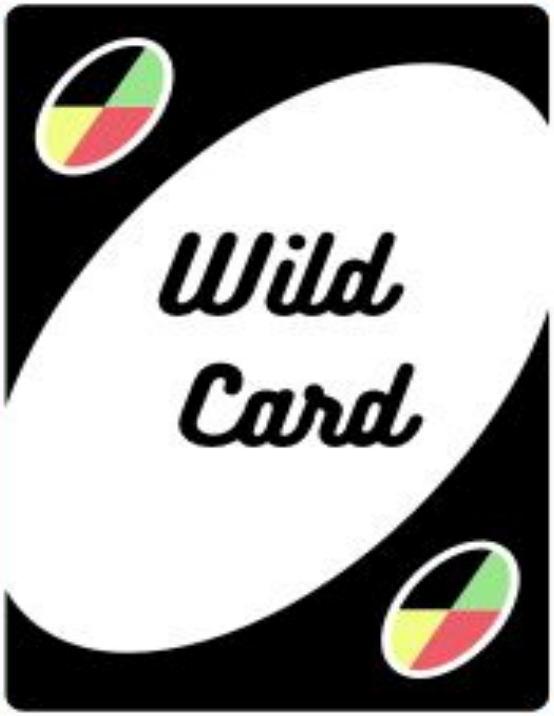

5

How did you subtract 0.03 from 94.8? What happens when you subtract hundredths from tenths?

Grade 5

imagine learning

Grade 5

imagine learning

Grade 5

imagine learning

Grade 5

imagine learning

Grade 5

imagine learning

Grade 5

imagine learning